Count Around the House

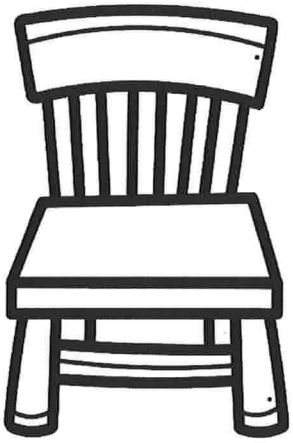

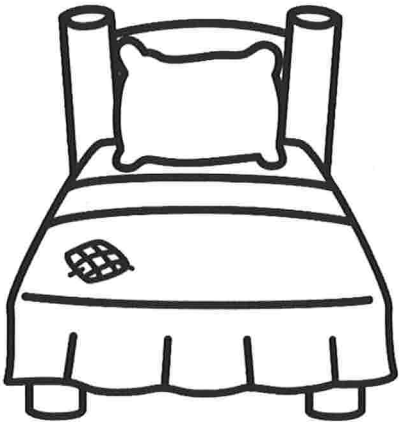

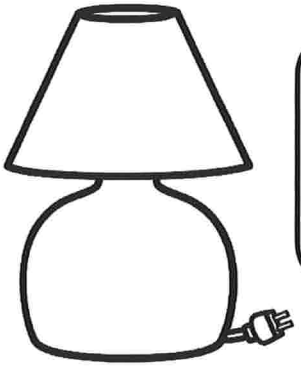

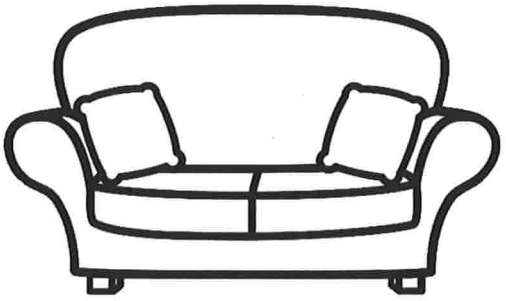

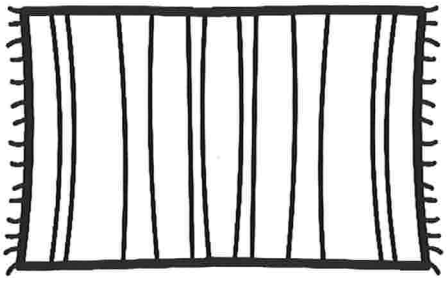

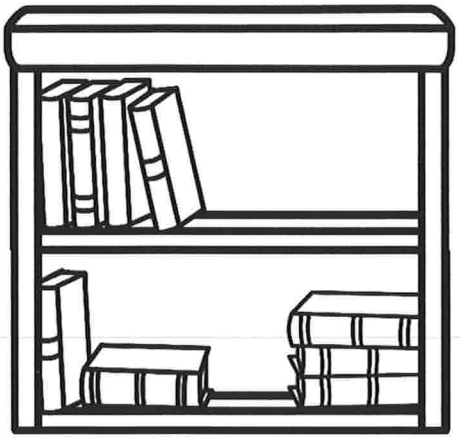

Find the objects around your home and count how many there are.

© Natalie Lynn 2020

Count Around the Kitchen

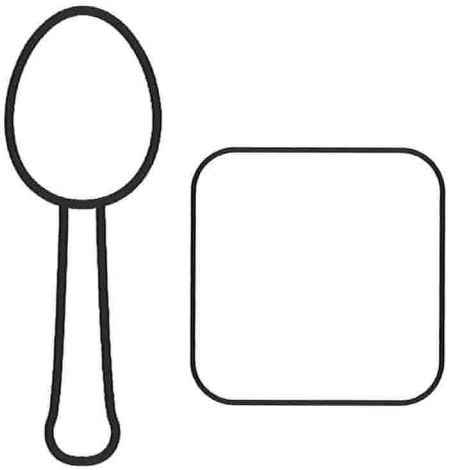

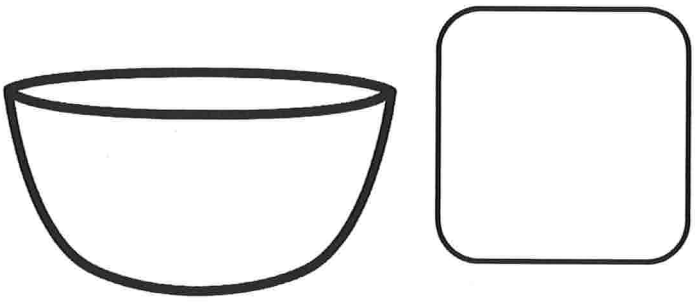

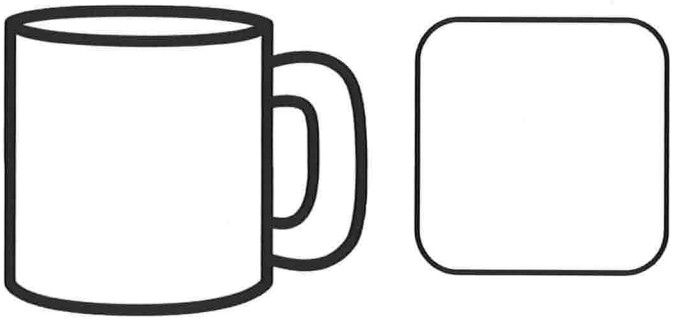

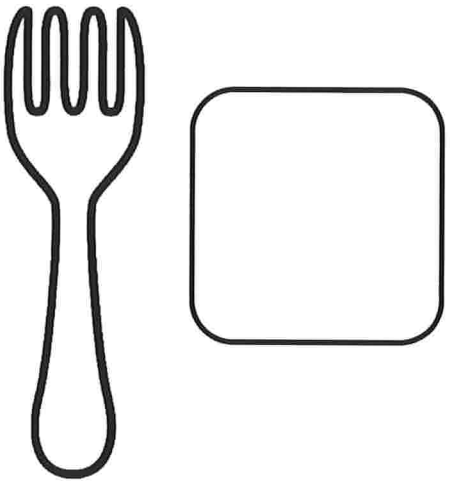

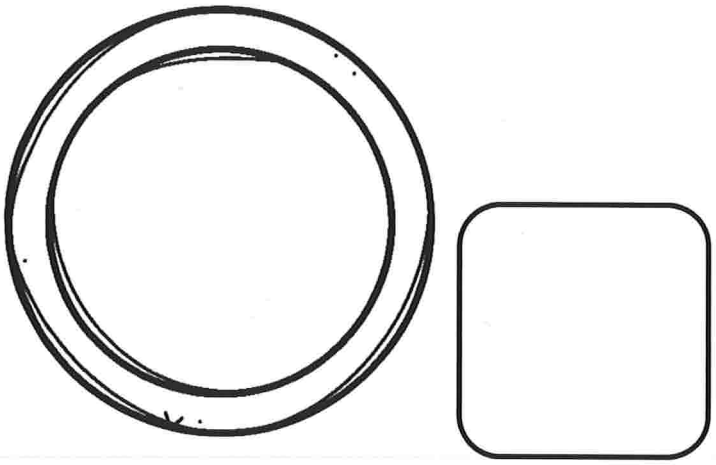

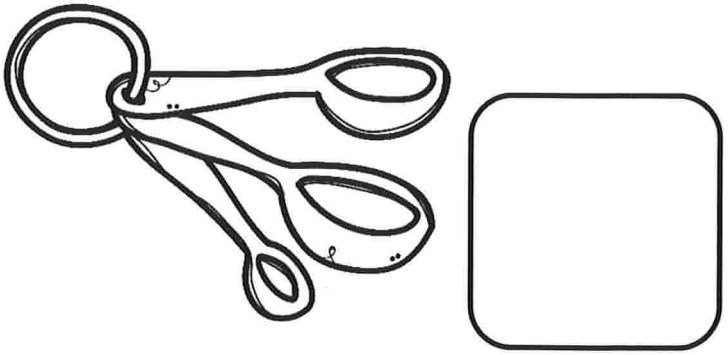

Find the objects in your kitchen and count how many there are.

© Natalie Lynn 2020

Count Around the Room

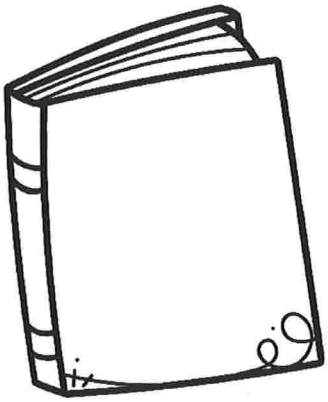

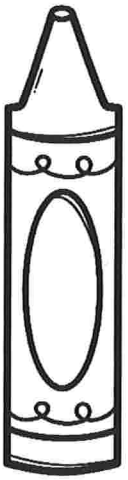

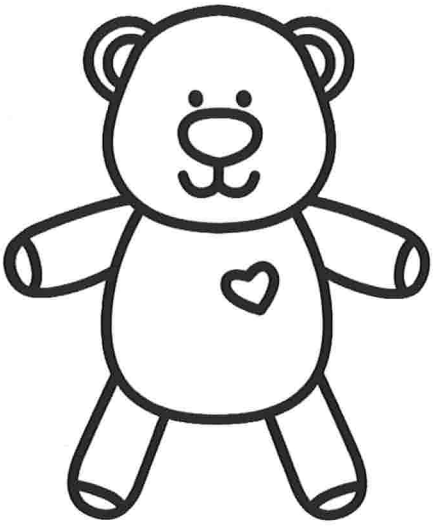

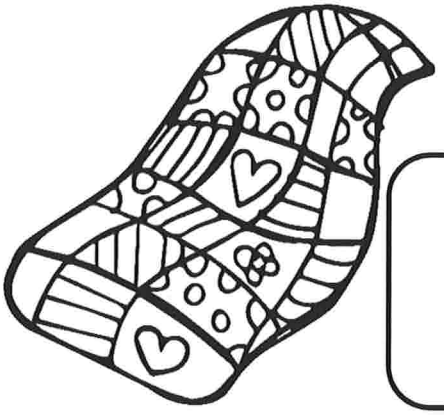

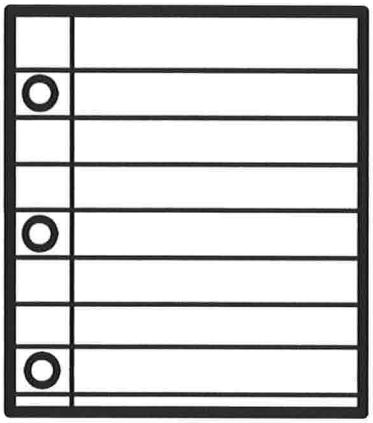

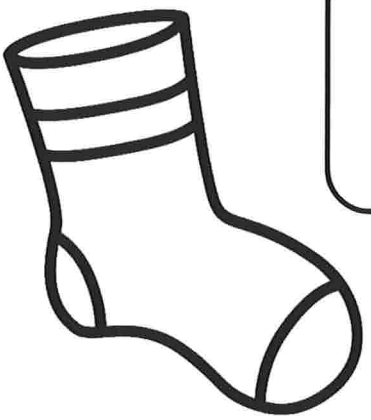

Find the objects in your room and count how many there are.

© Natalie Lynn 2020

Count Around the Room

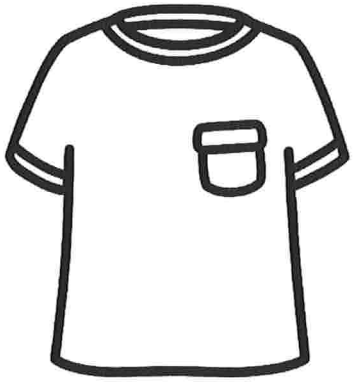

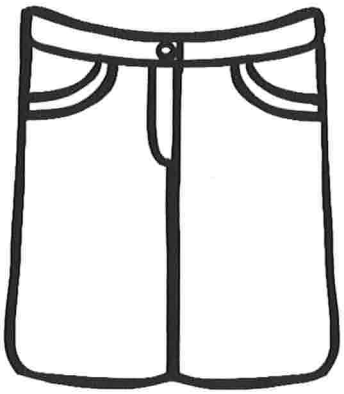

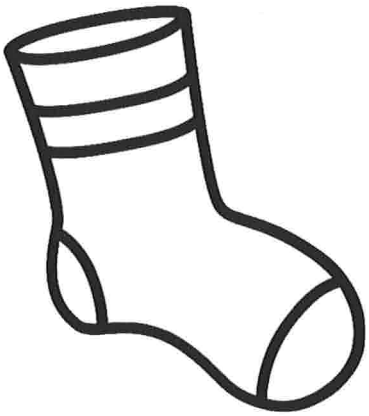

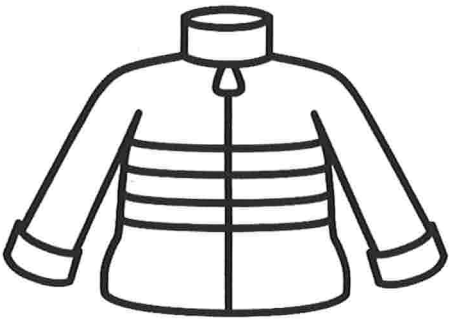

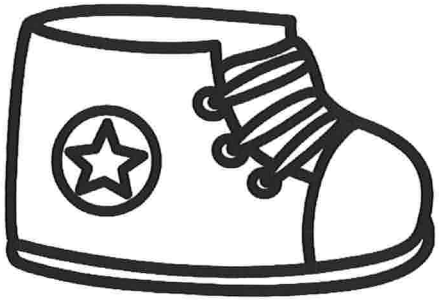

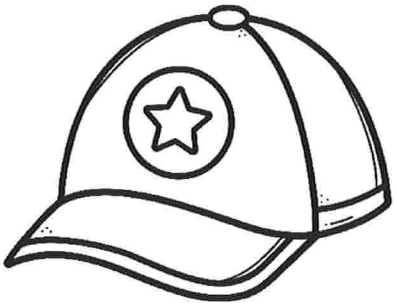

Find the objects in your room and count how many there are.

© Natalie Lynn 2020

Add Around the House

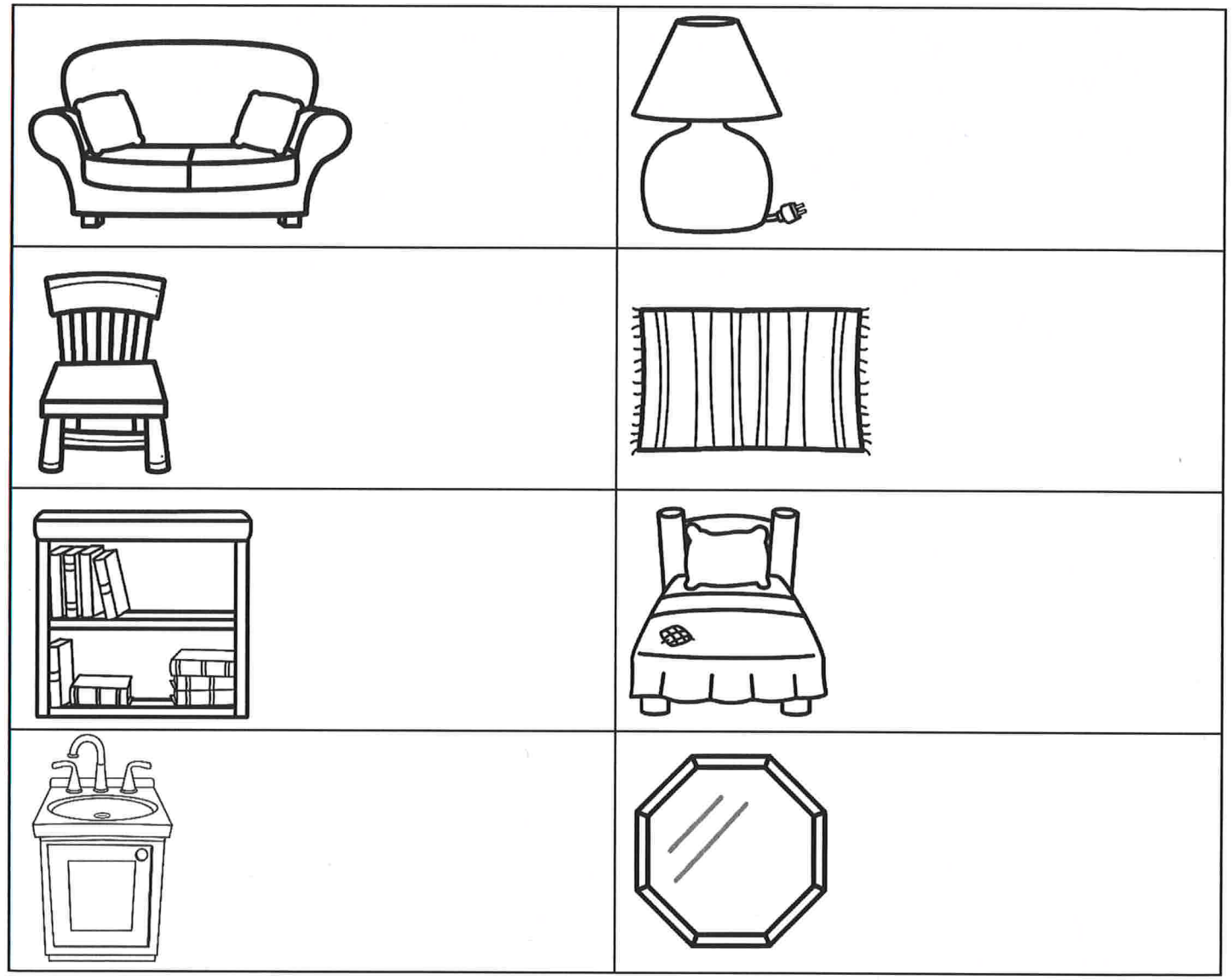

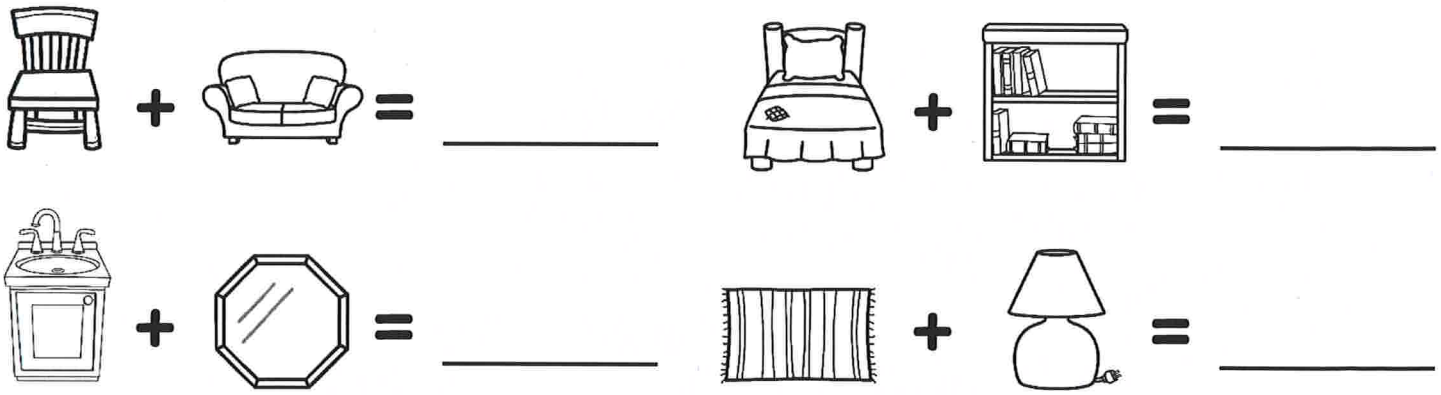

Find the objects around your home and count how many there are.

Then, answer the addition problems.

© Natalie Lynn 2020

Add Around the Kitchen

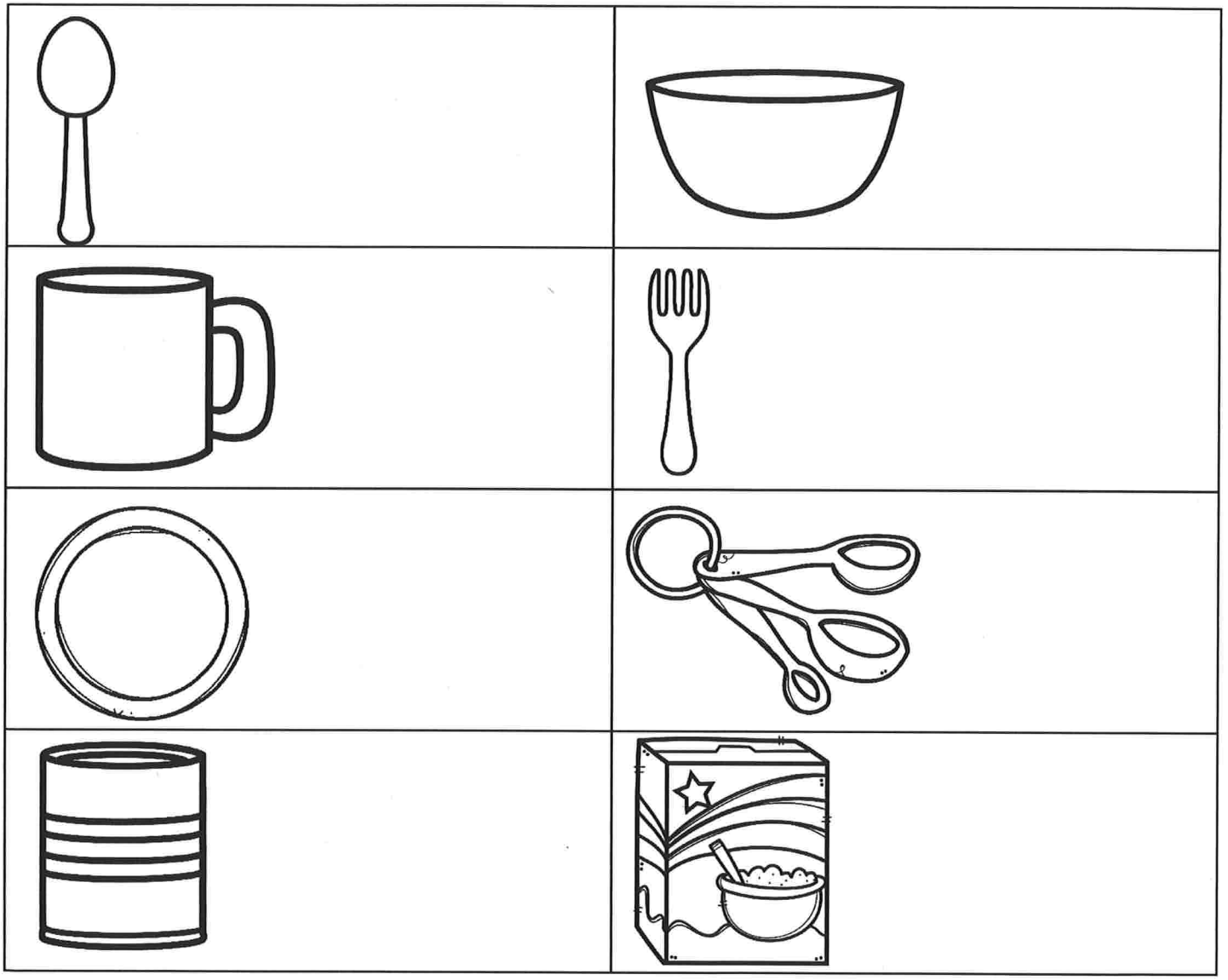

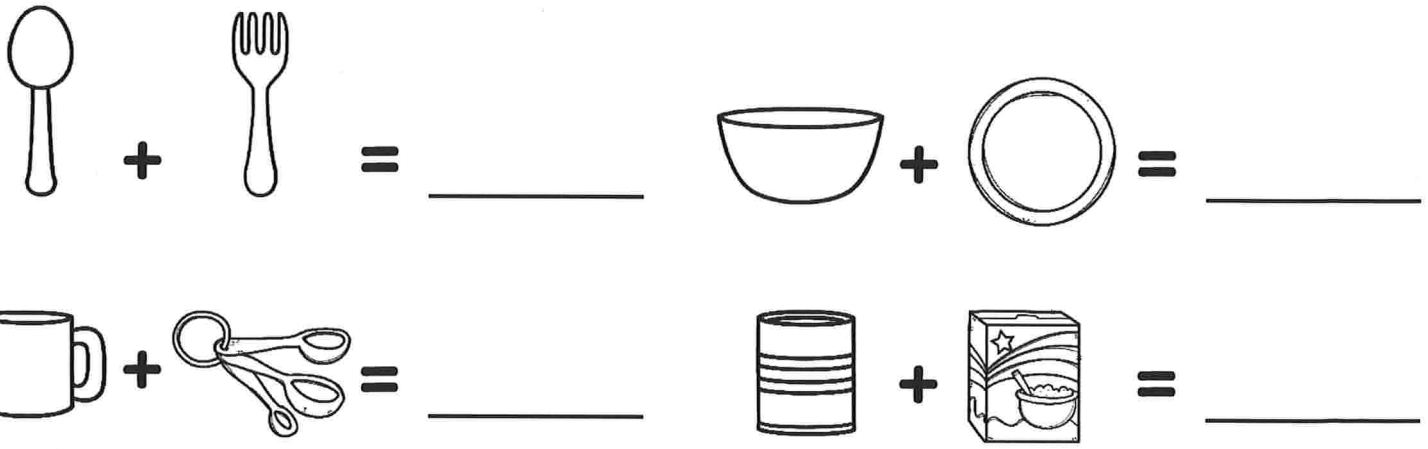

Find the objects around your kitchen and count how many there are. Then, answer the addition problems.

© Natalie Lynn 2020

Add Around the Room

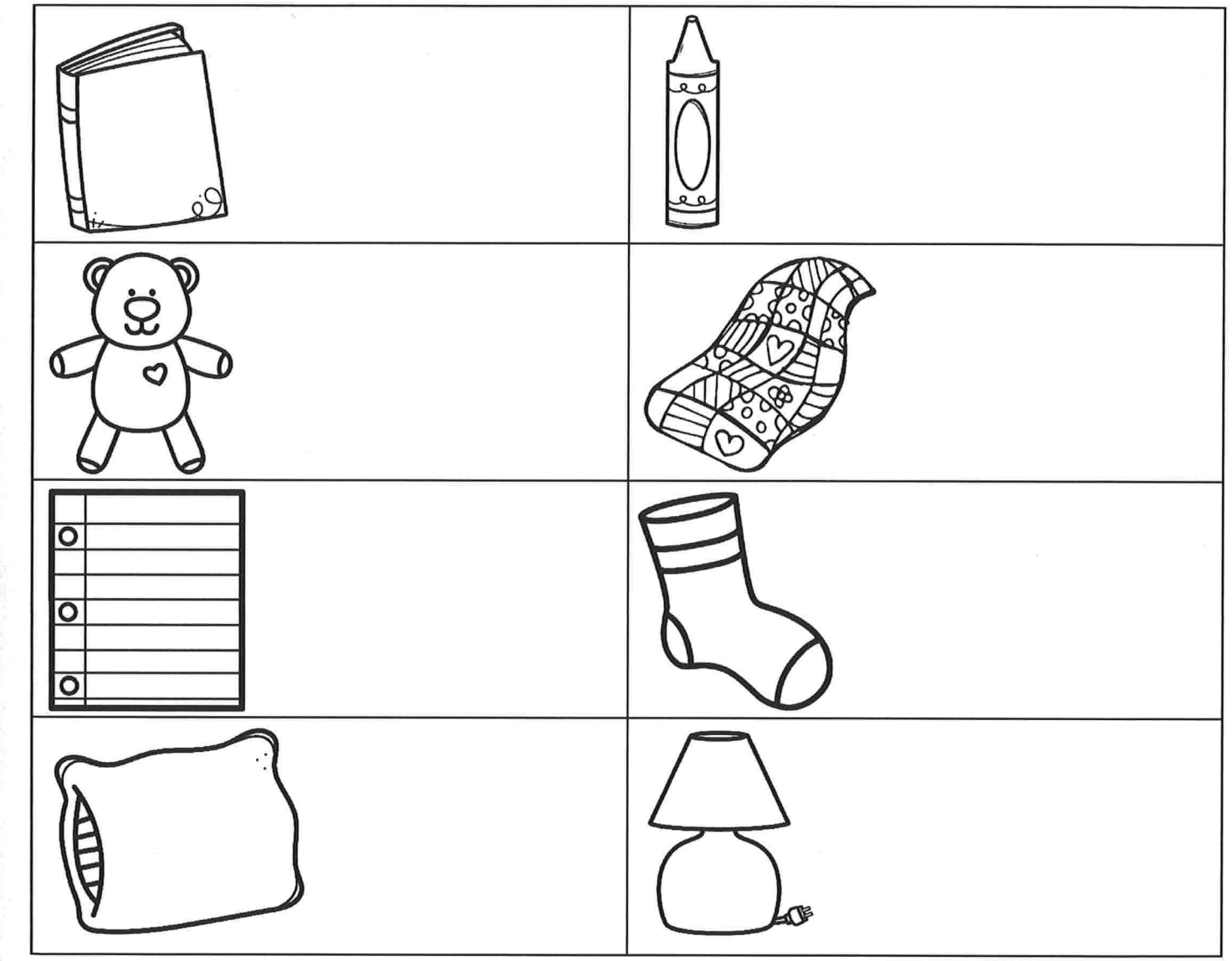

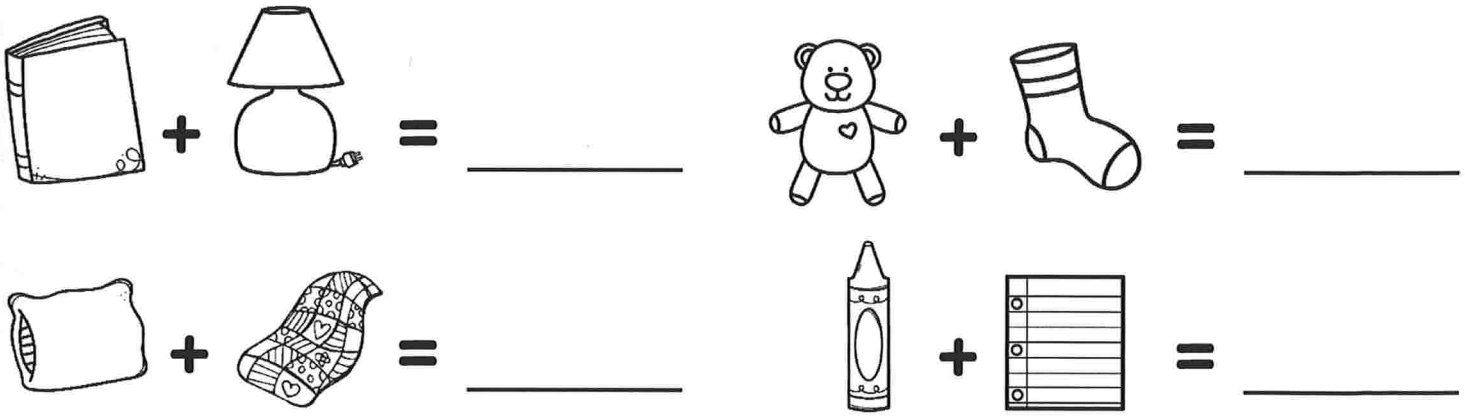

Find the objects around your room and count how many there are.

Then, answer the addition problems.

© Natalie Lynn 2020

Add Around the Room

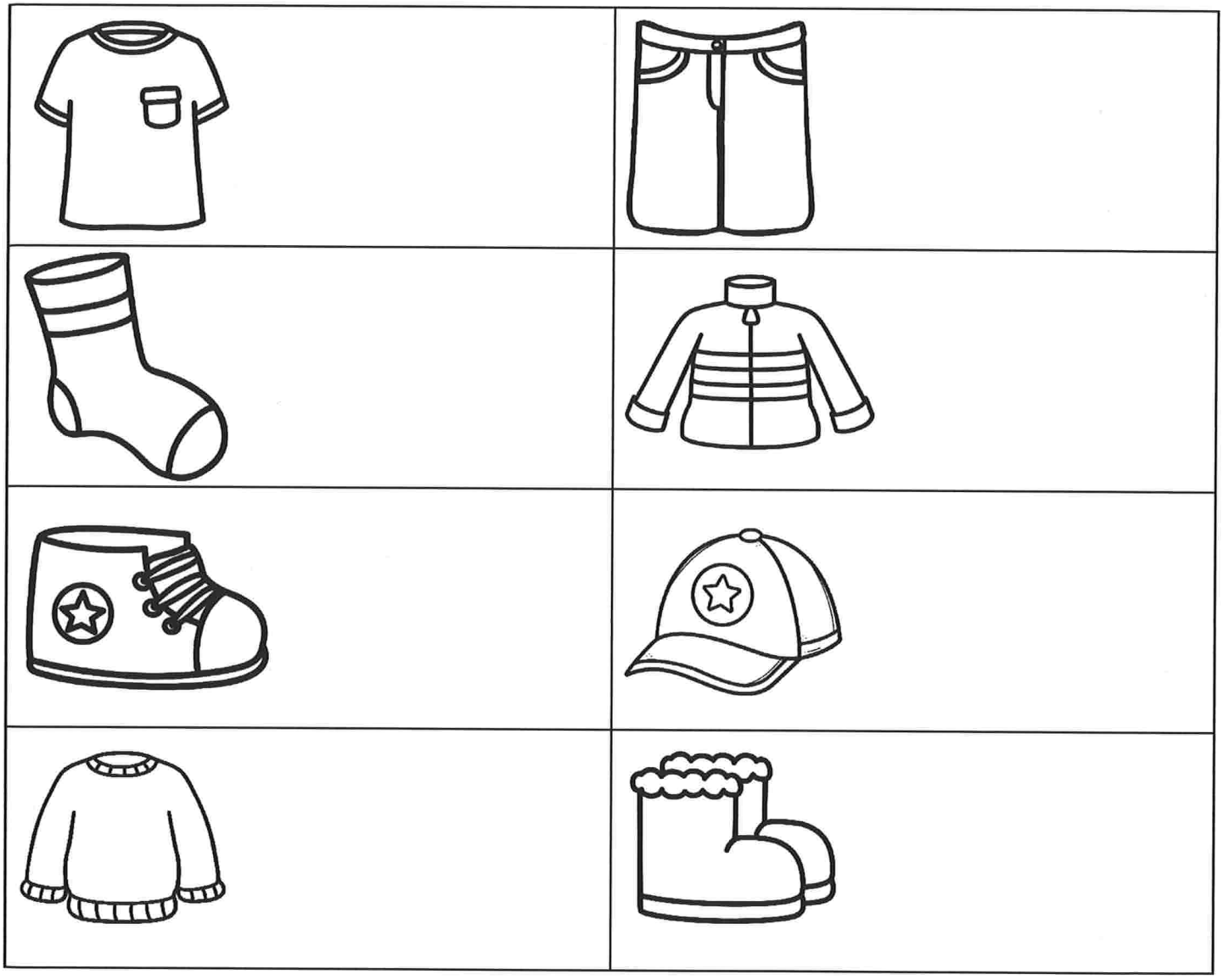

Find the objects around your room and count how many there are.

Then, answer the addition problems.

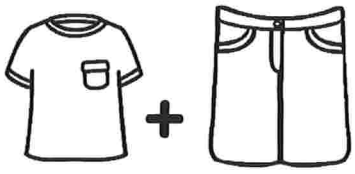 = _____

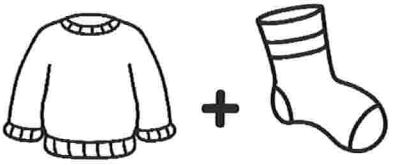 = _____

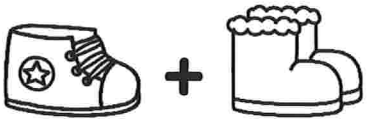 = _____

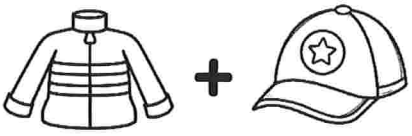 = _____

© Natalie Lynn 2020